IP Addressing and Subnetting

Workbook

Version 2.0

11111110

10010101

00011011

10000110

11010011

Student Name:

IP Address Classes

Class A	1 – 127	(Network 127 is reserved for loopback and internal testing)		
		Leading bit pattern	0	00000000.00000000.00000000.00000000 Network . Host . Host . Host
Class B	128 – 191	Leading bit pattern	10	10000000.00000000.00000000.00000000 Network . Network . Host . Host
Class C	192 – 223	Leading bit pattern	110	11000000.00000000.00000000.00000000 Network . Network . Network . Host
Class D	224 – 239	(Reserved for multicast)		
Class E	240 – 255	(Reserved for experimental, used for research)		

Private Address Space

Class A	10.0.0.0 to 10.255.255.255
Class B	172.16.0.0 to 172.31.255.255
Class C	192.168.0.0 to 192.168.255.255

Default Subnet Masks

Class A	255.0.0.0
Class B	255.255.0.0
Class C	255.255.255.0

Produced by: Robb Jones

Special Thanks to Melvin Baker and Jim Dorsch
for taking the time to check this workbook for errors,
and to everyone who has sent in suggestions to improve the series.

Workbooks included in the series:

IP Addressing and Subnetting Workbooks
ACLs - Access Lists Workbooks
VLSM Variable-Length Subnet Mask Workbooks

Binary To Decimal Conversion

128	64	32	16	8	4	2	1	Answers
1	0	0	1	0	0	1	0	146
0	1	1	1	0	1	1	1	119
1	1	1	1	1	1	1	1	
1	1	0	0	0	1	0	1	
1	1	1	1	0	1	1	0	
0	0	0	1	0	0	1	1	
1	0	0	0	0	0	0	1	
0	0	1	1	0	0	0	1	
0	1	1	1	1	0	0	0	
1	1	1	1	0	0	0	0	
0	0	1	1	1	0	1	1	
0	0	0	0	0	1	1	1	
						00011011		
						10101010		
						01101111		
						11111000		
						00100000		
						01010101		
						00111110		
						00000011		
						11101101		
						11000000		

Scratch Area

128 64
16 32
2 16
146 4
2
1
119

Decimal To Binary Conversion

Use all 8 bits for each problem

128	64	32	16	8	4	2	1 = 255	
1	1	1	0	1	1	1	0	238
0	0	1	0	0	0	1	0	34
								123
								50
								255
								200
								10
								138
								1
								13
								250
								107
								224
								114
								192
								172
								100
								119
								57
								98
								179
								2

Scratch Area

238
-128
110
-64
46
-32
14
-8
6
-4
2
-2
0

34
-32
2
-2
0

Address Class Identification

Address	Class
10.250.1.1	A
150.10.15.0	B
192.14.2.0	_____
148.17.9.1	_____
193.42.1.1	_____
126.8.156.0	_____
220.200.23.1	_____
230.230.45.58	_____
177.100.18.4	_____
119.18.45.0	_____
249.240.80.78	_____
199.155.77.56	_____
117.89.56.45	_____
215.45.45.0	_____
199.200.15.0	_____
95.0.21.90	_____
33.0.0.0	_____
158.98.80.0	_____
219.21.56.0	_____

Network & Host Identification

Circle the network portion of these addresses:

177.100.18.4

119.18.45.0

209.240.80.78

199.155.77.56

117.89.56.45

215.45.45.0

192.200.15.0

95.0.21.90

33.0.0.0

158.98.80.0

217.21.56.0

10.250.1.1

150.10.15.0

192.14.2.0

148.17.9.1

193.42.1.1

126.8.156.0

220.200.23.1

Circle the host portion of these addresses:

10.15.123.50

171.2.199.31

198.125.87.177

223.250.200.222

17.45.222.45

126.201.54.231

191.41.35.112

155.25.169.227

192.15.155.2

123.102.45.254

148.17.9.155

100.25.1.1

195.0.21.98

25.250.135.46

171.102.77.77

55.250.5.5

218.155.230.14

10.250.1.1

Network Addresses

Using the IP address and subnet mask shown write out the network address:

188.10.18.2
255.255.0.0 188 . 10 . 0 . 0

10.10.48.80
255.255.255.0 10 . 10 . 48 . 0

192.149.24.191
255.255.255.0 _____

150.203.23.19
255.255.0.0 _____

10.10.10.10
255.0.0.0 _____

186.13.23.110
255.255.255.0 _____

223.69.230.250
255.255.0.0 _____

200.120.135.15
255.255.255.0 _____

27.125.200.151
255.0.0.0 _____

199.20.150.35
255.255.255.0 _____

191.55.165.135
255.255.255.0 _____

28.212.250.254
255.255.0.0 _____

Host Addresses

Using the IP address and subnet mask shown write out the host address:

188.10.18.2
255.255.0.0 _____ 0 . 0 . 18 . 2 _____

10.10.48.80
255.255.255.0 _____ 0 . 0 . 0 . 80 _____

222.49.49.11
255.255.255.0 _____

128.23.230.19
255.255.0.0 _____

10.10.10.10
255.0.0.0 _____

200.113.123.11
255.255.255.0 _____

223.169.23.20
255.255.0.0 _____

203.20.35.215
255.255.255.0 _____

117.15.2.51
255.0.0.0 _____

199.120.15.135
255.255.255.0 _____

191.55.165.135
255.255.255.0 _____

48.21.25.54
255.255.0.0 _____

Default Subnet Masks

Write the correct default subnet mask for each of the following addresses:

177.100.18.4	255 . 255 . 0 . 0
119.18.45.0	255 . 0 . 0 . 0
191.249.234.191	_____
223.23.223.109	_____
10.10.250.1	_____
126.123.23.1	_____
223.69.230.250	_____
192.12.35.105	_____
77.251.200.51	_____
189.210.50.1	_____
88.45.65.35	_____
128.212.250.254	_____
193.100.77.83	_____
125.125.250.1	_____
1.1.10.50	_____
220.90.130.45	_____
134.125.34.9	_____
95.250.91.99	_____

ANDING With
Default subnet masks

Every IP address must be accompanied by a subnet mask. By now you should be able to look at an IP address and tell what class it is. Unfortunately your computer doesn't think that way. For your computer to determine the network and subnet portion of an IP address it must "AND" the IP address with the subnet mask.

Default Subnet Masks:

Class A	255.0.0.0
Class B	255.255.0.0
Class C	255.255.255.0

ANDING Equations:

1 AND 1 = 1
1 AND 0 = 0
0 AND 1 = 0
0 AND 0 = 0

Sample:

What you see...

IP Address: 192 . 100 . 10 . 33

What you can figure out in your head...

Address Class:	C
Network Portion:	**192 . 100 . 10** . 33
Host Portion:	192 . 100 . 10 . **33**

In order for you computer to get the same information it must AND the IP address with the subnet mask in binary.

	Network	Host	
IP Address:	1 1 0 0 0 0 0 0 . 0 1 1 0 0 1 0 0 . 0 0 0 0 1 0 1 0	. 0 0 1 0 0 0 0 1	(192 . 100 . 10 . 33)
Default Subnet Mask:	1 1 1 1 1 1 1 1 . 0 1 1 1 1 1 1 1 . 1 1 1 1 1 1 1 1	. 0 0 0 0 0 0 0 0	(255 . 255 . 255 . 0)
AND:	1 1 0 0 0 0 0 0 . 0 1 1 0 0 1 0 0 . 0 0 0 0 1 0 1 0	. 0 0 0 0 0 0 0 0	(192 . 100 . 10 . 0)

ANDING with the default subnet mask allows your computer to figure out the network portion of the address.

ANDING With
Custom subnet masks

When you take a single network such as 192.100.10.0 and divide it into five smaller networks (192.100.10.16, 192.100.10.32, 192.100.10.48, 192.100.10.64, 192.100.10.80) the outside world still sees the network as 192.100.10.0, but the internal computers and routers see five smaller subnetworks. Each independent of the other. This can only be accomplished by using a custom subnet mask. A custom subnet mask borrows bits from the host portion of the address to create a subnetwork address between the network and host portions of an IP address. In this example each range has 14 usable addresses in it. The computer must still AND the IP address against the custom subnet mask to see what the network portion is and which subnetwork it belongs to.

IP Address: 192 . 100 . 10 . 0
Custom Subnet Mask: 255.255.255.240

Address Ranges:
192.10.10.0 to 192.100.10.15
192.100.10.16 to 192.100.10.31
192.100.10.32 to 192.100.10.47 (Range in the sample below)
192.100.10.48 to 192.100.10.63
192.100.10.64 to 192.100.10.79
192.100.10.80 to 192.100.10.95
192.100.10.96 to 192.100.10.111
192.100.10.112 to 192.100.10.127
192.100.10.128 to 192.100.10.143
192.100.10.144 to 192.100.10.159
192.100.10.160 to 192.100.10.175
192.100.10.176 to 192.100.10.191
192.100.10.192 to 192.100.10.207
192.100.10.208 to 192.100.10.223
192.100.10.224 to 192.100.10.239
192.100.10.240 to 192.100.10.255

	Network	Sub Network	Host	
IP Address:	1 1 0 0 0 0 0 0 . 0 1 1 0 0 1 0 0 . 0 0 0 0 1 0 1 0	. 0 0 1 0	0 0 0 1	(192 . 100 . 10 . 33)
Custom Subnet Mask:	1 1 1 1 1 1 1 1 . 0 1 1 1 1 1 1 1 . 1 1 1 1 1 1 1 1	. 1 1 1 1	0 0 0 0	(255 . 255 . 255 . 240)
AND:	1 1 0 0 0 0 0 0 . 0 1 1 0 0 1 0 0 . 0 0 0 0 1 0 1 0	. 0 0 1 0	0 0 0 0	(192 . 100 . 10 . 32)

Four bits borrowed from the host portion of the address for the custom subnet mask.

The ANDING process of the four borrowed bits shows which range of IP addresses this particular address will fall into.

In the next set of problems you will determine the necessary information to determine the correct subnet mask for a variety of IP addresses.

How to determine the number of subnets and the number of hosts per subnet

Two formulas can provide this basic information:

Number of subnets = 2^s (Second subnet formula: **Number of subnets = 2^s - 2**)

Number of hosts per subnet = 2^h - 2

Both formulas calculate the number of hosts or subnets based on the number of binary bits used. For example if you borrow three bits from the host portion of the address use the *number of subnets* formula to determine the total number of subnets gained by borrowing the three bits. This would be 2^3 or 2 x 2 x 2 = 8 subnets

To determine the number of hosts per subnet you would take the number of binary bits used in the host portion and apply this to the *number of hosts per subnet* formula If five bits are in the host portion of the address this would be 2^5 or 2 x 2 x 2 x 2 x 2 = 32 hosts.

When dealing with the *number of hosts per subnet* you have to subtract two addresses from the range. The first address in every range is the subnet number. The last address in every range is the broadcast address. These two addresses cannot be assigned to any device in the network which is why you have to subtract two addresses to find the number of usable addresses in each range.

For example if two bits are borrowed for the network portion of the address you can easily determine the number of subnets and hosts per subnets using the two formulas.

195 . 223 . 50 . 0 0 | 0 0 0 0 0 0

The number of subnets created by borrowing 2 bits is 2^2 or 2 x 2 = 4 subnets.

The number of hosts created by leaving 6 bits is 2^6 - 2 or 2 x 2 x 2 x 2 x 2 x 2 = 64 - 2 = 62 usable hosts per subnet.

What about that second subnet formula:

Number of subnets = 2^s - 2

In some instances the first and last subnet range of addresses are reserved. This is similar to the first and last host addresses in each range of addreses.

The first range of addresses is the ***zero subnet***. The subnet number for the *zero subnet* is also the subnet number for the classful subnet address.

The last range of addresses is the ***broadcast subnet***. The broadcast address for the last subnet in *the broadcast subnet* is the same as the classful broadcast address.

Class C Address unsubnetted:

195. 223 . 50 . 0

195.223.50.0 to 195.223.50.255

Notice that the subnet and broadcast addresses match.

Class C Address subnetted (2 bits borrowed):

195. 223 . 50 . 0 0 | 0 0 0 0 0 0

(Invalid range) (0) 195.223.50.0 to 195.223.50.63
(1) 195.223.50.64 to 195.223.50.127
(2) 195.223.50.128 to 195.223.50.191
(Invalid range) (3) 195.223.50.192 to 195.223.50.255

The primary reason the the zero and broadcast subnets were not used had to do pirmarily with the broadcast addresses. If you send a broadcast to 195.223.255 are you sending it to all 255 addresses in the classful C address or just the 62 usable addresses in the broadcast range?

The **CCNA** and **CCENT** certification exams may have questions which will require you to determine which formula to use, and whehter or not you can use the first and last subnets. Use the chart below to help decide.

When to use which formula to determine the number of subnets	
Use the **2^s - 2** formula and **<u>don't use</u>** the zero and broadcast ranges if...	Use the **2^s** formula and **<u>use</u>** the zero and broadcast ranges if...
Classful routing is used	Classless routing or VLSM is used
RIP version 1 is used	RIP version 2, EIGRP, or OSPF is used
The ***no ip subnet zero*** command is configured on your router	The ***ip subnet zero*** command is configured on your router (default setting)
	No other clues are given

Bottom line for the CCNA exams; if a question does not give you any clues as to whether or not to allow these two subnets, assume you can use them.

This workbook has you use the number of subnets = 2^s formula.

Custom Subnet Masks

Problem 1

Number of needed subnets **14**
Number of needed usable hosts **14**
Network Address **192.10.10.0**

Address class C

Default subnet mask 255 . 255 . 255 . 0

Custom subnet mask 255 . 255 . 255 . 240

Total number of subnets 16

Total number of host addresses 16

Number of usable addresses 14

Number of bits borrowed 4

Show your work for Problem 1 in the space below.

		256	128	64	32	16	8	4	2	– Number of Hosts
Number of Subnets	–	2	4	8	16	32	64	128	256	
		128	64	32	16	8	4	2	1	– Binary values
192 . 10 . 10 .		0	0	0	0	0	0	0	0	

Add the binary value numbers to the left of the line to create the custom subnet mask.

$$\begin{array}{r} 128 \\ 64 \\ 32 \\ +16 \\ \hline 240 \end{array}$$

$$\begin{array}{r} 16 \\ -2 \\ \hline 14 \end{array}$$

Observe the total number of hosts.

Subtract 2 for the number of usable hosts.

Custom Subnet Masks

Problem 2

Number of needed subnets **1000**
Number of needed usable hosts **60**
Network Address **165.100.0.0**

Address class B

Default subnet mask 255 . 255 . 0 . 0

Custom subnet mask 255 . 255 . 255 . 192

Total number of subnets 1,024

Total number of host addresses 64

Number of usable addresses 62

Number of bits borrowed 10

Show your work for Problem 2 in the space below.

Number of Hosts –	65,536	32,768	16,384	8,192	4,096	2,048	1,024	512	. 256	128	64	32	16	8	4	2		
Number of Subnets –	2	4	8	16	32	64	128	256.	512	1024	2048	4,096	8,192	16,384	32,768	65,536		
Binary values –	128	64	32	16	8	4	2	1	. 128	64	32	16	8	4	2	1		
165 . 100 .	0	0	0	0	0	0	0	0	. 0	0	0	0	0	0	0	0		

Add the binary value numbers to the left of the line to create the custom subnet mask.

```
128
 64
 32
 16
  8
  4
  2
 +1
---
255
```

```
128
+64
---
192
```

```
 64
 -2
---
 62
```

Observe the total number of hosts.

Subtract 2 for the number of usable hosts.

Custom Subnet Masks

Problem 3

/26 indicates the total number of bits used for the network and subnetwork portion of the address. All bits remaining belong to the host portion of the address.

Network Address **148.75.0.0 /26**

Address class B

Default subnet mask 255 . 255 . 0 . 0

Custom subnet mask 255 . 255 . 255 . 192

Total number of subnets 1,024

Total number of host addresses 64

Number of usable addresses 62

Number of bits borrowed 10

Show your work for Problem 3 in the space below.

Number of Hosts –	65,536	32,768	16,384	8,192	4,096	2,048	1,024	512	.	256	128	64	32	16	8	4	2	
Number of Subnets –	2	4	8	16	32	64	128	256.		512	1024	2048	4,096	8,192	16,384	32,768	65,536	
Binary values –	128	64	32	16	8	4	2	1	.	128	64	32	16	8	4	2	1	
148 . 75 .	0	0	0	0	0	0	0	0	.	0	0	0	0	0	0	0	0	

Add the binary value numbers to the left of the line to create the custom subnet mask.

```
  128
   64
   32
   16
    8
    4
    2
   +1
  ---
  255
```

```
 128
+64
---
192
```

```
  64
  -2
  --
  62
```

Observe the total number of hosts.

Subtract 2 for the number of usable hosts.

```
1024
  -2
----
1,022
```

Subtract 2 for the total number of subnets to get the usable number of subnets.

Custom Subnet Masks

Problem 4

Number of needed subnets **6**
Number of needed usable hosts **30**
Network Address **195.85.8.0**

Address class _____

Default subnet mask _____

Custom subnet mask _____

Total number of subnets _____

Total number of host addresses _____

Number of usable addresses _____

Number of bits borrowed _____

Show your work for <u>Problem 5</u> in the space below.

		256	128	64	32	16	8	4	2	– Number of Hosts
Number of Subnets	–	2	4	8	16	32	64	128	256	
		128	64	32	16	8	4	2	1	– Binary values
195 . 85 . 8 .		0	0	0	0	0	0	0	0	

Custom Subnet Masks

Problem 5

Number of needed subnets **6**
Number of needed usable hosts **30**
Network Address **210.100.56.0**

Address class _____

Default subnet mask _____

Custom subnet mask _____

Total number of subnets _____

Total number of host addresses _____

Number of usable addresses _____

Number of bits borrowed _____

Show your work for <u>Problem 4</u> in the space below.

		256	128	64	32	16	8	4	2	- Number of Hosts
Number of Subnets	-	2	4	8	16	32	64	128	256	
		128	64	32	16	8	4	2	1	- Binary values
210 . 100 . 56 .		0	0	0	0	0	0	0	0	

Custom Subnet Masks

Problem 6

Number of needed subnets **126**
Number of needed usable hosts **131,070**
Network Address **118.0.0.0**

Address class _____

Default subnet mask _____

Custom subnet mask _____

Total number of subnets _____

Total number of host addresses _____

Number of usable addresses _____

Number of bits borrowed _____

Show your work for Problem 6 in the space below.

Number of Hosts	1			4,194,304	2097,152	1048,576	524,288	262,144	131,072		65,536	32,768	16,384	8,192	4,096	2,048	1,024	512		256	128	64	32	16	8	4	2
Number of Subnets	-	2	4	8	16	32	64	128	256	.	512	1,024	2048	4,096	8,192	16,384	32,768	65,536	.	131,072	262,144	524,288	1048,576	2097,152	4,194,304			
Binary values	-128	64	32	16	8	4	2	1	.	128	64	32	16	8	4	2	1	.	128	64	32	16	8	4	2	1		
118.	0	0	0	0	0	0	0	0	0	.	0	0	0	0	0	0	0	0	.	0	0	0	0	0	0	0	0	

Custom Subnet Masks

Problem 7

Number of needed subnets **2000**
Number of needed usable hosts **15**
Network Address **178.100.0.0**

Address class _____

Default subnet mask _____

Custom subnet mask _____

Total number of subnets _____

Total number of host addresses _____

Number of usable addresses _____

Number of bits borrowed _____

Show your work for <u>Problem 7</u> in the space below.

Number of Hosts –	65,536	32,768	16,384	8,192	4,096	2,048	1,024	512	.	256	128	64	32	16	8	4	2	
Number of Subnets –	2	4	8	16	32	64	128	256.		512	1024	2048	4,096	8,192	16,384	32,768	65,536	
Binary values –	128	64	32	16	8	4	2	1	.	128	64	32	16	8	4	2	1	
178 . 100 .	0	0	0	0	0	0	0	0	.	0	0	0	0	0	0	0	0	

Custom Subnet Masks

Problem 8

Number of needed subnets **3**
Number of needed usable hosts **45**
Network Address **200.175.14.0**

Address class _____

Default subnet mask _____

Custom subnet mask _____

Total number of subnets _____

Total number of host addresses _____

Number of usable addresses _____

Number of bits borrowed _____

Show your work for Problem 8 in the space below.

Custom Subnet Masks

Problem 9

Number of needed subnets **60**
Number of needed usable hosts **1,000**
Network Address **128.77.0.0**

Address class _____

Default subnet mask _____

Custom subnet mask _____

Total number of subnets _____

Total number of host addresses _____

Number of usable addresses _____

Number of bits borrowed _____

Show your work for Problem 9 in the space below.

Custom Subnet Masks

Problem 10

Number of needed usable hosts **60**

Network Address **198.100.10.0**

Address class _____

Default subnet mask _____

Custom subnet mask _____

Total number of subnets _____

Total number of host addresses _____

Number of usable addresses _____

Number of bits borrowed _____

Show your work for Problem 10 in the space below.

Custom Subnet Masks

Problem 11

Number of needed subnets **250**

Network Address **101.0.0.0**

Address class _____

Default subnet mask _____

Custom subnet mask _____

Total number of subnets _____

Total number of host addresses _____

Number of usable addresses _____

Number of bits borrowed _____

Show your work for Problem 11 in the space below.

Custom Subnet Masks

Problem 12

Number of needed subnets **5**

Network Address **218.35.50.0**

Address class _____

Default subnet mask _____

Custom subnet mask _____

Total number of subnets _____

Total number of host addresses _____

Number of usable addresses _____

Number of bits borrowed _____

Show your work for Problem 12 in the space below.

Custom Subnet Masks

Problem 13

Number of needed usable hosts **25**

Network Address **218.35.50.0**

Address class _____

Default subnet mask _____

Custom subnet mask _____

Total number of subnets _____

Total number of host addresses _____

Number of usable addresses _____

Number of bits borrowed _____

Show your work for Problem 13 in the space below.

Custom Subnet Masks

Problem 14

Number of needed subnets **10**

Network Address **172.59.0.0**

Address class _____

Default subnet mask _____

Custom subnet mask _____

Total number of subnets _____

Total number of host addresses _____

Number of usable addresses _____

Number of bits borrowed _____

Show your work for Problem 14 in the space below.

Custom Subnet Masks

Problem 15

Number of needed usable hosts **50**

Network Address **172.59.0.0**

Address class _____

Default subnet mask _____

Custom subnet mask _____

Total number of subnets _____

Total number of host addresses _____

Number of usable addresses _____

Number of bits borrowed _____

Show your work for Problem 15 in the space below.

Custom Subnet Masks

Problem 16

Number of needed usable hosts **29**

Network Address **23.0.0.0**

Address class _____

Default subnet mask _____

Custom subnet mask _____

Total number of subnets _____

Total number of host addresses _____

Number of usable addresses _____

Number of bits borrowed _____

Show your work for Problem 16 in the space below.

Subnetting

Problem 1

Number of needed subnets **14**
Number of needed usable hosts **14**
Network Address **192.10.10.0**

Address class C

Default subnet mask 255 . 255 . 255 . 0

Custom subnet mask 255 . 255 . 255 . 240

Total number of subnets 16

Total number of host addresses 16

Number of usable addresses 14

Number of bits borrowed 4

What is the 4th subnet range? 192.10.10.48 to 192.10.10.63

What is the subnet number for the 8th subnet? 192 . 10 . 10 . 112

What is the subnet broadcast address for the 13th subnet? 192 . 10 . 10 . 207

What are the assignable addresses for the 9th subnet? 192.10.10.129 to 192.10.10.142

Show your work for Problem 1 in the space below.

	256	128	64	32	16	8	4	2	–	Number of Hosts
Number of Subnets –	2	4	8	16	32	64	128	256		
	128	64	32	16	8	4	2	1	–	Binary values
192. 10 . 10 .	0	0	0	0	0	0	0	0		

(1)	0	0	0	0	192.10.10.0	to	192.10.10.15
(2)	0	0	0	1	192.10.10.16	to	192.10.10.31
(3)	0	0	1	0	192.10.10.32	to	192.10.10.47
(4)	0	0	1	1	192.10.10.48	to	192.10.10.63
(5)	0	1	0	0	192.10.10.64	to	192.10.10.79
(6)	0	1	0	1	192.10.10.80	to	192.10.10.95
(7)	0	1	1	0	192.10.10.96	to	192.10.10.111
(8)	0	1	1	1	192.10.10.112	to	192.10.10.127
(9)	1	0	0	0	192.10.10.128	to	192.10.10.143
(10)	1	0	0	1	192.10.10.144	to	192.10.10.159
(11)	1	0	1	0	192.10.10.160	to	192.10.10.175
(12)	1	0	1	1	192.10.10.176	to	192.10.10.191
(13)	1	1	0	0	192.10.10.192	to	192.10.10.207
(14)	1	1	0	1	192.10.10.208	to	192.10.10.223
(15)	1	1	1	0	192.10.10.224	to	192.10.10.239
(16)	1	1	1	1	192.10.10.240	to	192.10.10.255

Custom subnet mask
128
64
32
+16
240

Usable subnets
16
−2
14

Usable hosts
16
−2
14

The binary value of the last bit borrowed is the range. In this problem the range is 16.

The first address in each subnet range is the subnet number.

The last address in each subnet range is the subnet broadcast address.

Subnetting

Problem 2

Number of needed subnets **1000**
Number of needed usable hosts **60**
Network Address **165.100.0.0**

Address class B

Default subnet mask 255 . 255 . 0 . 0

Custom subnet mask 255 . 255 . 255 . 192

Total number of subnets 1,024

Total number of host addresses 64

Number of usable addresses 62

Number of bits borrowed 10

What is the 15th subnet range? 165.100.3.128 to 165.100.3.191

What is the subnet number for the 6th subnet? 165 . 100 . 1 . 64

What is the subnet broadcast address for the 6th subnet? 165 . 100 . 1 . 127

What are the assignable addresses for the 9th subnet? 165.100.2.1 to 165.100.0.62

Show your work for Problem 2 in the space below.

Number of Hosts –	65,536	32,768	16,384	8,192	4,096	2,048	1,024	512	.	256	128	64	32	16	8	4	2
Number of Subnets –	2	4	8	16	32	64	128	256	.	512	1024	2048	4,096	8,192	16,384	32,768	65,536
Binary values –	128	64	32	16	8	4	2	1	.	128	64	32	16	8	4	2	1
165 . 100 .	0	0	0	0	0	0	0	0	.	0	0	0	0	0	0	0	0

Usable hosts: 64 − 2 = 62

Custom subnet mask: 128 + 64 = 192

128, 64, 32, 16, 8, 4, 2, +1 = 255

The binary value of the last bit borrowed is the range. In this problem the range is 64.

The first address in each subnet range is the subnet number.

The last address in each subnet range is the subnet broadcast address.

(1)												0	165.100.0.0	to	165.100.0.63
(2)												1	165.100.0.64	to	165.100.0.127
(3)											1	0	165.100.0.128	to	165.100.0.191
(4)											1	1	165.100.0.192	to	165.100.0.255
(5)								1	.	0	0		165.100.1.0	to	165.100.1.63
(6)								1	.	0	1		165.100.1.64	to	165.100.1.127
(7)								1	.	1	0		165.100.1.128	to	165.100.1.191
(8)								1	.	1	1		165.100.1.192	to	165.100.1.255
(9)							1	0	.	0	0		165.100.2.0	to	165.100.2.63
(10)							1	0	.	0	1		165.100.2.64	to	165.100.2.127
(11)							1	0	.	1	0		165.100.2.128	to	165.100.2.191
(12)							1	0	.	1	1		165.100.2.192	to	165.100.2.255
(13)							1	1	.	0	0		165.100.3.0	to	165.100.3.63
(14)							1	1	.	0	1		165.100.3.64	to	165.100.3.127
(15)							1	1	.	1	0		165.100.3.128	to	165.100.3.191
(16)							1	1	.	1	1		165.100.3.192	to	165.100.3.255
													Down to		
(1023)	1	1	1	1	1	1	1	1	.	1	0		165.100.255.128	to	165.100.255.191
(1024)	1	1	1	1	1	1	1	1	.	1	1		165.100.255.192	to	165.100.255.255

Subnetting

Problem 3

Hint: It is possible to borrow one bit to create two subnets.

Number of needed subnets **2**

Network Address **195.223.50.0**

Address class _____

Default subnet mask _____

Custom subnet mask _____

Total number of subnets _____

Total number of host addresses _____

Number of usable addresses _____

Number of bits borrowed _____

What is the 2nd subnet range? _____

What is the subnet number for the 2nd subnet? _____

What is the subnet broadcast address for the 1st subnet? _____

What are the assignable addresses for the 1st subnet? _____

Show your work for <u>Problem 3</u> in the space below.

		256	128	64	32	16	8	4	2	- Number of Hosts
Number of Subnets	-	2	4	8	16	32	64	128	256	
		128	64	32	16	8	4	2	1	- Binary values
195. 223 . 50 .		0	0	0	0	0	0	0	0	

Subnetting

Problem 4

Number of needed subnets **750**

Network Address **190.35.0.0**

Address class _____

Default subnet mask _____

Custom subnet mask _____

Total number of subnets _____

Total number of host addresses _____

Number of usable addresses _____

Number of bits borrowed _____

What is the 15th subnet range? _____

What is the subnet number for the 13th subnet? _____

What is the subnet broadcast address for the 10th subnet? _____

What are the assignable addresses for the 6th subnet? _____

Show your work for <u>Problem 4</u> in the space below.

Subnetting

Problem 5

Number of needed usable hosts **6**

Network Address **126.0.0.0**

Address class _____

Default subnet mask _____

Custom subnet mask _____

Total number of subnets _____

Total number of host addresses _____

Number of usable addresses _____

Number of bits borrowed _____

What is the 2nd subnet range? _____

What is the subnet number for the 5th subnet? _____

What is the subnet broadcast address for the 7th subnet? _____

What are the assignable addresses for the 10th subnet? _____

Show your work for <u>Problem 5</u> in the space below.

Subnetting

Problem 6

Number of needed subnets **10**

Network Address **192.70.10.0**

Address class _____

Default subnet mask _____

Custom subnet mask _____

Total number of subnets _____

Total number of host addresses _____

Number of usable addresses _____

Number of bits borrowed _____

What is the 9th subnet range? _____

What is the subnet number for the 4th subnet? _____

What is the subnet broadcast address for the 12th subnet? _____

What are the assignable addresses for the 10th subnet? _____

Show your work for <u>Problem 6</u> in the space below.

Subnetting

Problem 7

Network Address **10.0.0.0 /16**

Address class _____

Default subnet mask _____

Custom subnet mask _____

Total number of subnets _____

Total number of host addresses _____

Number of usable addresses _____

Number of bits borrowed _____

What is the 11th subnet range? _____

What is the subnet number for the 6th subnet? _____

What is the subnet broadcast address for the 2nd subnet? _____

What are the assignable addresses for the 9th subnet? _____

Show your work for Problem 7 in the space below.

Subnetting

Problem 8

Number of needed subnets **5**

Network Address **172.50.0.0**

Address class _____

Default subnet mask _____

Custom subnet mask _____

Total number of subnets _____

Total number of host addresses _____

Number of usable addresses _____

Number of bits borrowed _____

What is the 4th subnet range? _____

What is the subnet number for the 5th subnet? _____

What is the subnet broadcast address for the 6th subnet? _____

What are the assignable addresses for the 3rd subnet? _____

Show your work for Problem 8 in the space below.

Subnetting

Problem 9

Number of needed usable hosts **28**

Network Address **172.50.0.0**

Address class _____

Default subnet mask _____

Custom subnet mask _____

Total number of subnets _____

Total number of host addresses _____

Number of usable addresses _____

Number of bits borrowed _____

What is the 2nd subnet range? _____

What is the subnet number for the 10th subnet? _____

What is the subnet broadcast address for the 4th subnet? _____

What are the assignable addresses for the 6th subnet? _____

Show your work for Problem 9 in the space below.

Subnetting

Problem 10

Number of needed subnets **45**

Network Address **220.100.100.0**

Address class _____

Default subnet mask _____

Custom subnet mask _____

Total number of subnets _____

Total number of host addresses _____

Number of usable addresses _____

Number of bits borrowed _____

What is the 5th subnet range? _____

What is the subnet number for the 4th subnet? _____

What is the subnet broadcast address for the 13th subnet? _____

What are the assignable addresses for the 12th subnet? _____

Show your work for <u>Problem 10</u> in the space below.

Subnetting

Problem 11

Number of needed usable hosts **8,000**
Network Address **135.70.0.0**

Address class _____

Default subnet mask _____

Custom subnet mask _____

Total number of subnets _____

Total number of host addresses _____

Number of usable addresses _____

Number of bits borrowed _____

What is the 6th subnet range? _____

What is the subnet number for the 7th subnet? _____

What is the subnet broadcast address for the 3rd subnet? _____

What are the assignable addresses for the 5th subnet? _____

Show your work for Problem 11 in the space below.

Subnetting

Problem 12

Number of needed usable hosts **45**

Network Address **198.125.50.0**

Address class _____

Default subnet mask _____

Custom subnet mask _____

Total number of subnets _____

Total number of host addresses _____

Number of usable addresses _____

Number of bits borrowed _____

What is the 2nd subnet range? _____

What is the subnet number for the 2nd subnet? _____

What is the subnet broadcast address for the 4th subnet? _____

What are the assignable addresses for the 3rd subnet? _____

Show your work for Problem 12 in the space below.

Subnetting

Problem 13

Network Address **165.200.0.0 /26**

Address class _____

Default subnet mask _____

Custom subnet mask _____

Total number of subnets _____

Total number of host addresses _____

Number of usable addresses _____

Number of bits borrowed _____

What is the 10th subnet range? _____

What is the subnet number for the 11th subnet? _____

What is the subnet broadcast address for the 1023rd subnet? _____

What are the assignable addresses for the 1022nd subnet? _____

Show your work for Problem 13 in the space below.

Subnetting

Problem 14

Number of needed usable hosts **16**

Network Address **200.10.10.0**

Address class _____

Default subnet mask _____

Custom subnet mask _____

Total number of subnets _____

Total number of host addresses _____

Number of usable addresses _____

Number of bits borrowed _____

What is the 7th subnet range? _____

What is the subnet number for the 5th subnet? _____

What is the subnet broadcast address for the 4th subnet? _____

What are the assignable addresses for the 6th subnet? _____

Show your work for Problem 14 in the space below.

Subnetting

Problem 15

Network Address **93.0.0.0 \19**

Address class _____

Default subnet mask _____

Custom subnet mask _____

Total number of subnets _____

Total number of host addresses _____

Number of usable addresses _____

Number of bits borrowed _____

What is the 15th subnet range? _____

What is the subnet number for the 9th subnet? _____

What is the subnet broadcast address for the 7th subnet? _____

What are the assignable addresses for the 12th subnet? _____

Show your work for Problem 15 in the space below.

Practical Subnetting 1

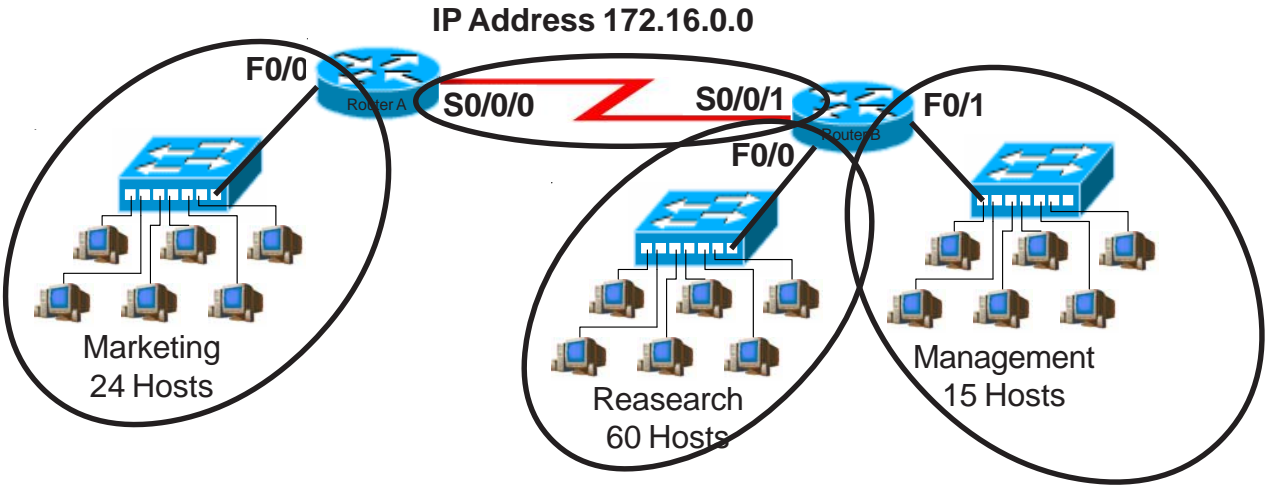

Based on the information in the graphic shown, design a network addressing scheme that will supply the **minimum number of subnets**, and allow enough extra subnets and hosts for 100% growth in both areas. Circle each subnet on the graphic and answer the questions below.

Address class	B
Custom subnet mask	255.255.224.0
Minimum number of subnets needed	4
Extra subnets required for 100% growth (Round up to the next whole number)	+ 4
Total number of subnets needed	= 8
Number of host addresses in the largest subnet group	60
Number of addresses needed for 100% growth in the largest subnet (Round up to the next whole number)	+ 60
Total number of address needed for the largest subnet	= 120

Start with the first subnet and arrange your sub-networks from the largest group to the smallest.

IP address range for Research	172.16.0.0 to 172.31.255
IP address range for Marketing	172.16.32.0 to 172.63.255
IP address range for Management	172.16.64.0 to 172.95.255
IP address range for Router A to Router B serial connection	172.16.96.0 to 172.127.255

Show your work for Practical Subnetting 1 in the space below.

Number of Hosts	-																															
Number of Subnets	-																															
Binary values	-																															
172 . 16 .	0	0	0	0	0	0	0	0	0	.	0	0	0	0	0	0	0	0														

Practical Subnetting 2

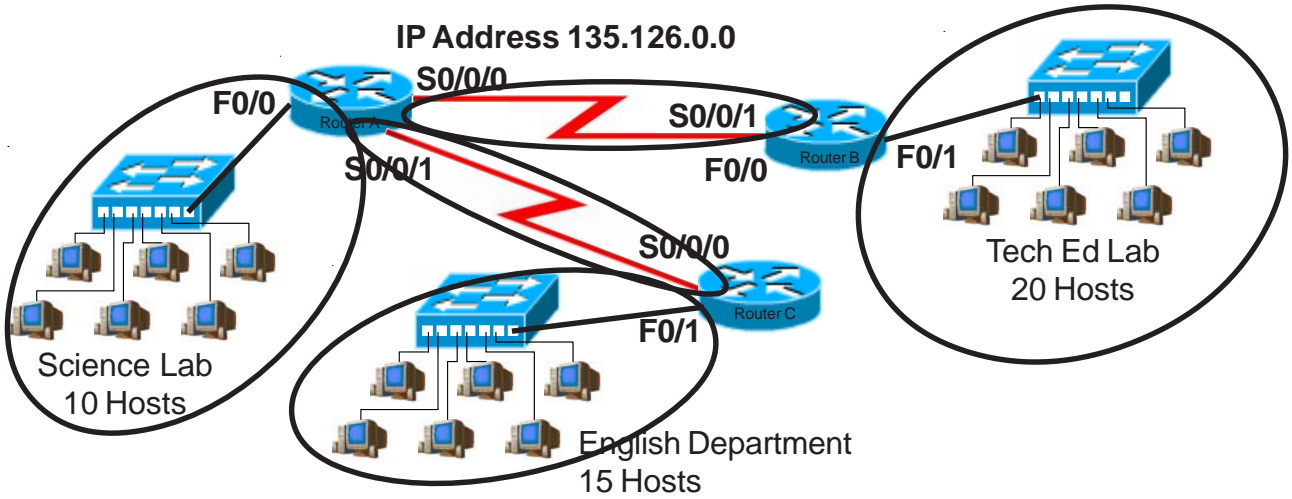

Based on the information in the graphic shown, design a network addressing scheme that will supply the **minimum number of hosts per subnet**, and allow enough extra subnets and hosts for 30% growth in all areas. Circle each subnet on the graphic and answer the questions below.

Address class B

Custom subnet mask 255.255.255.224

Minimum number of subnets needed 5

Extra subnets required for 30% growth + 2
(Round up to the next whole number)

Total number of subnets needed = 7

Number of host addresses in the largest subnet group 20

Number of addresses needed for 30% growth in the largest subnet + 6
(Round up to the next whole number)

Total number of address needed for the largest subnet = 26

Start with the first subnet and arrange your sub-networks from the largest group to the smallest.

IP address range for Tech Ed 135.126.0.0 to 135.126.0.31

IP address range for English 135.126.0.32 to 135.126.0.63

IP address range for Science 135.126.0.64 to 135.126.0.95

IP address range for Router A to Router B serial connection 135.126.0.96 to 135.126.0.127

IP address range for Router A to Router B serial connection 135.126.0.128 to 135.126.0.159

Show your work for Problem 2 in the space below.

Number of Hosts –	65,536	32,768	16,384	8,192	4,096	2,048	1,024	512	.	256	128	64	32	16	8	4	2						
Number of Subnets –	2	4	8	16	32	64	128	256	.	512	1024	2048	4,096	8,192	16,384	32,768	65,536						
Binary values –	128	64	32	16	8	4	2	1	.	128	64	32	16	8	4	2	1						
135.	126	. 0	0	0	0	0	0	0	0	. 0	0	0	0	0	0	0	0						
													(1)		.			0	135.126.0.0	to	135.126.0.31
													(2)					1	135.126.0.32	to	135.126.0.63
													(3)				1	0	135.126.0.64	to	135.126.0.95
													(4)				1	1	135.126.0.96	to	135.126.0.127
													(5)			1	0	0	135.126.0.128	to	135.126.0.159
													(6)			1	0	1	135.126.0.160	to	135.126.0.191
													(7)			1	1	0	135.126.0.192	to	135.126.0.223
													(8)			1	1	1	135.126.0.224	to	135.126.0.255
													(9)	1	.	0	0	0	135.126.1.0	to	135.126.1.31
													(10)	1	.	0	0	1	135.126.1.32	to	135.126.1.63
													(11)	1	.	0	1	0	135.126.1.64	to	135.126.1.95
													(12)	1	.	0	1	1	135.126.1.96	to	135.126.1.127
													(13)	1		1	0	0	135.126.1.128	to	135.126.1.159
													(14)	1	.	1	0	1	135.126.1.160	to	135.126.1.191
													(15)	1	.	1	1	0	135.126.1.192	to	135.126.1.223
													(16)	1	.	1	1	1	135.1261.224	to	135.126.1.255

$$\begin{array}{r} 5 \\ \times .3 \\ \hline 1.5 \end{array}$$

(Round up to 2)

$$\begin{array}{r} 20 \\ \times .3 \\ \hline 6 \end{array}$$

Practical Subnetting 3

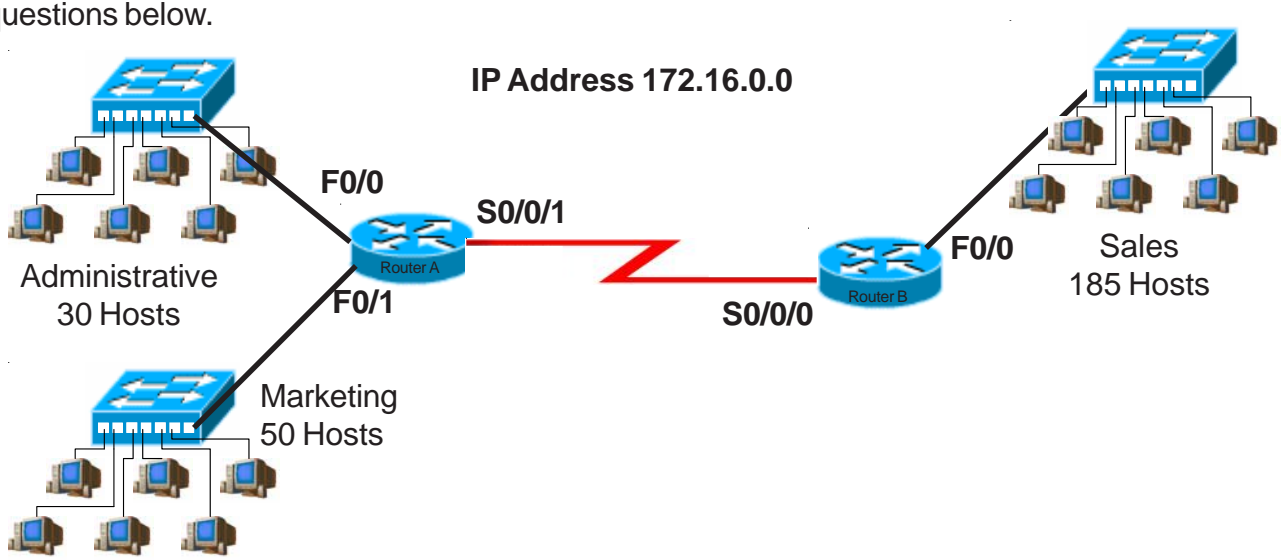

Based on the information in the graphic shown, design a classfull network addressing scheme that will supply the **minimum number of hosts per subnet**, and allow enough extra subnets and hosts for 25% growth in all areas. Circle each subnet on the graphic and answer the questions below.

Address class _____

Custom subnet mask _____

Minimum number of subnets needed _____

Extra subnets required for 25% growth + _____
(Round up to the next whole number)

Total number of subnets needed = _____

Number of host addresses in the largest subnet group _____

Number of addresses needed for 25% growth in the largest subnet + _____
(Round up to the next whole number)

Total number of address needed for the largest subnet = _____

Start with the first subnet and arrange your sub-networks from the largest group to the smallest.

IP address range for Sales _____

IP address range for Marketing _____

IP address range for Administrative _____

IP address range for Router A to Router B serial connection _____

Show your work for <u>Problem 3</u> in the space below.

Practical Subnetting 4

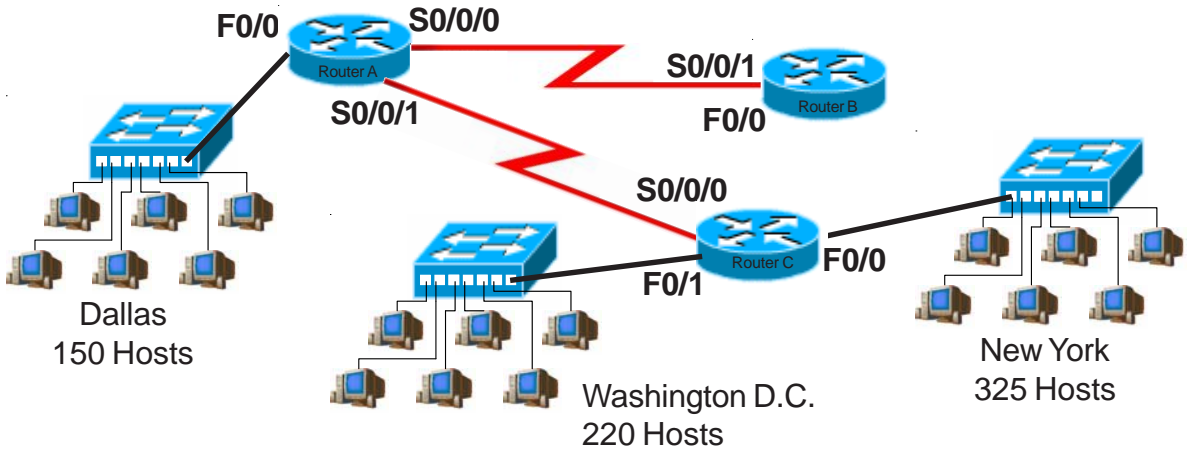

Based on the information in the graphic shown, design a network addressing scheme that will supply the **minimum number of subnets**, and allow enough extra subnets and hosts for 70% growth in all areas. Circle each subnet on the graphic and answer the questions below.

IP Address 135.126.0.0

Address class _____

Custom subnet mask _____

Minimum number of subnets needed _____

Extra subnets required for 70% growth + _____
(Round up to the next whole number)

Total number of subnets needed = _____

Number of host addresses in the largest subnet group _____

Number of addresses needed for 70% growth in the largest subnet + _____
(Round up to the next whole number)

Total number of address needed for the largest subnet = _____

Start with the first subnet and arrange your sub-networks from the largest group to the smallest.

IP address range for New York _____

IP address range for Washington D. C. _____

IP address range for Dallas _____

IP address range for Router A to Router B serial connection _____

IP address range for Router A to Router C serial connection _____

Show your work for <u>Problem 4</u> in the space below.

Practical Subnetting 5

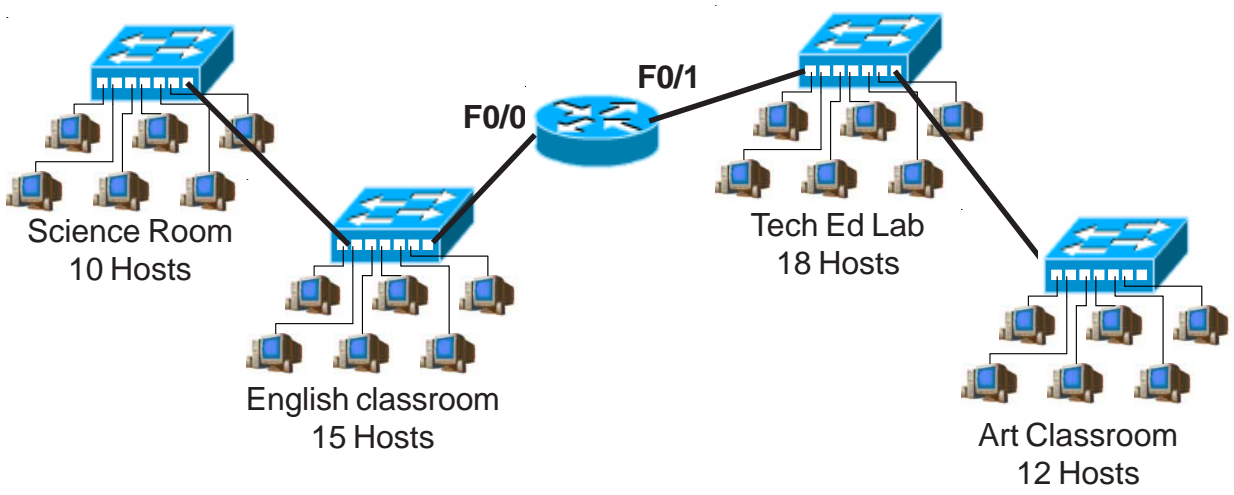

Based on the information in the graphic shown, design a network addressing scheme that will supply the **minimum number of hosts per subnet**, and allow enough extra subnets and hosts for 100% growth in all areas. Circle each subnet on the graphic and answer the questions below.

IP Address 210.15.10.0

Address class _____

Custom subnet mask _____

Minimum number of subnets needed _____

Extra subnets required for 100% growth + _____
(Round up to the next whole number)

Total number of subnets needed = _____

Number of host addresses in the largest subnet _____

Number of addresses needed for 100% growth in the largest subnet + _____
(Round up to the next whole number)

Total number of address needed for the largest subnet = _____

Start with the first subnet and arrange your sub-networks from the largest group to the smallest.

IP address range for Router F0/0 Port _____

IP address range for Router F0/1 Port _____

Show your work for <u>Problem 5</u> in the space below.

Practical Subnetting 6

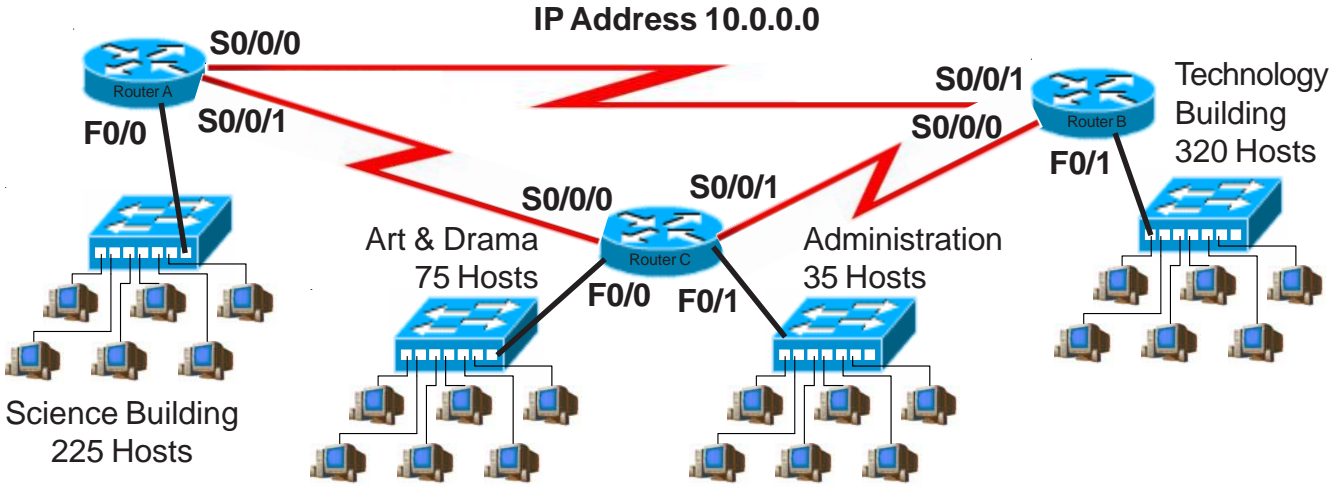

Based on the information in the graphic shown, design a network addressing scheme that will supply the **minimum number of subnets**, and allow enough extra subnets and hosts for 20% growth in all areas. Circle each subnet on the graphic and answer the questions below.

Address class _____

Custom subnet mask _____

Minimum number of subnets needed _____

Extra subnets required for 20% growth + _____
(Round up to the next whole number)

Total number of subnets needed = _____

Start with the first subnet and arrange your sub-networks from the largest group to the smallest.

IP address range for Technology _____

IP address range for Science _____

IP address range for Arts & Drama _____

IP Address range Administration _____

IP address range for Router A to Router B serial connection _____

IP address range for Router A to Router C serial connection _____

IP address range for Router B to Router C serial connection _____

Show your work for <u>Problem 6</u> in the space below.

Practical Subnetting 7

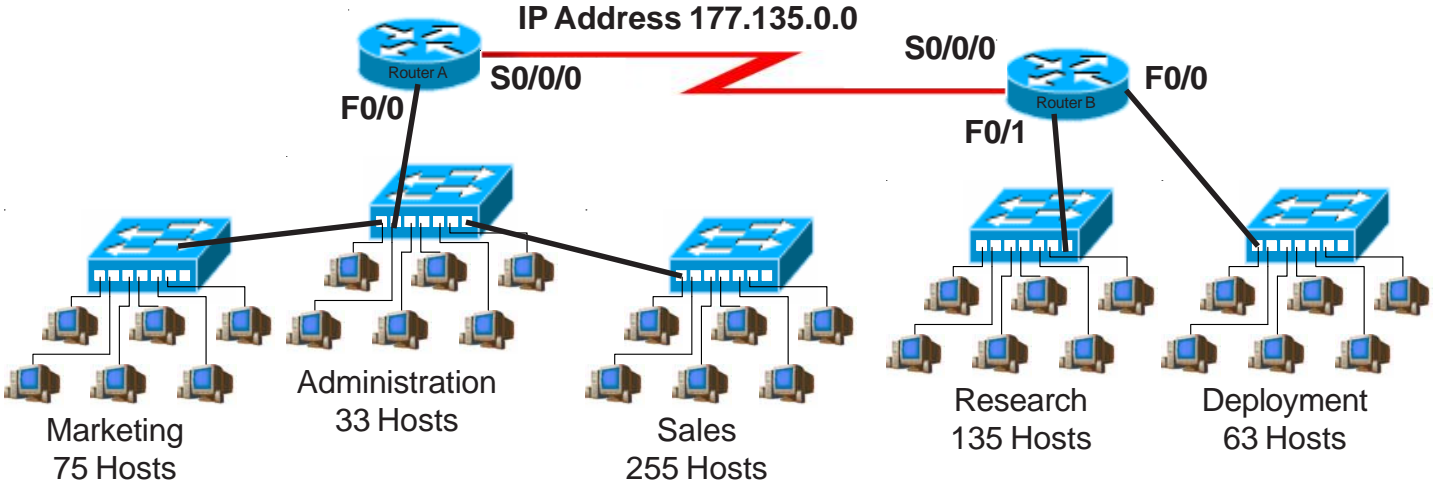

Based on the information in the graphic shown, design a network addressing scheme that will supply the **minimum number of hosts per subnet**, and allow enough extra subnets and hosts for 125% growth in all areas. Circle each subnet on the graphic and answer the questions below.

Address class _____

Custom subnet mask _____

Minimum number of subnets needed _____

Extra subnets required for 125% growth + _____
(Round up to the next whole number)

Total number of subnets needed = _____

Number of host addresses in the largest subnet group _____

Number of addresses needed for 125% growth in the largest subnet + _____
(Round up to the next whole number)

Total number of address needed for the largest subnet = _____

Start with the first subnet and arrange your sub-networks from the largest group to the smallest.

IP address range for Router A Port F0/0 _____

IP address range for Research _____

IP address range for Deployment _____

IP address range for Router A to Router B serial connection _____

Show your work for Problem 7 in the space below.

Practical Subnetting 8

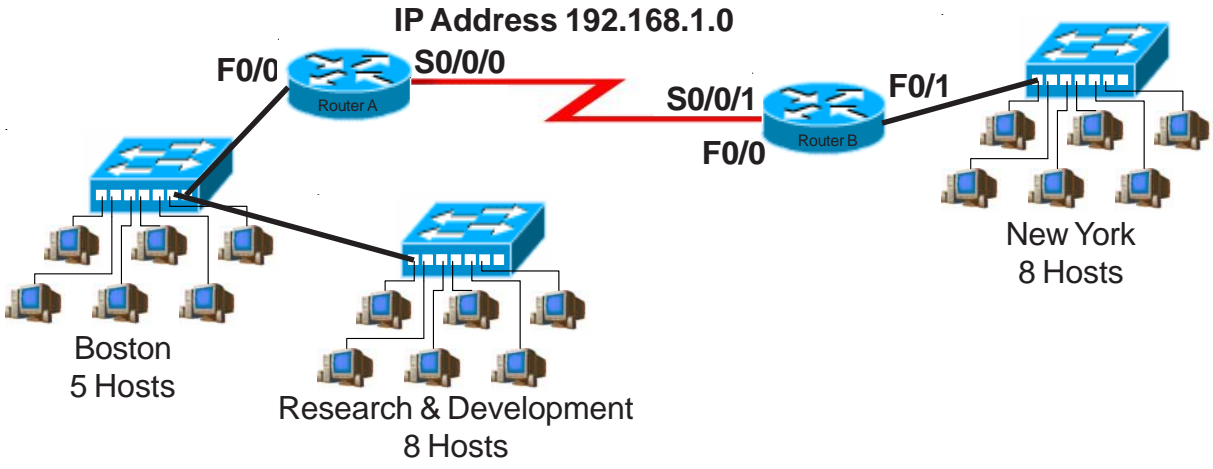

Based on the information in the graphic shown, design a network addressing scheme that will supply the **minimum number subnets**, and allow enough extra subnets and hosts for 85% growth in all areas. Circle each subnet on the graphic and answer the questions below.

Address class _____

Custom subnet mask _____

Minimum number of subnets needed _____

Extra subnets required for 85% growth + _____
(Round up to the next whole number)

Total number of subnets needed = _____

Number of host addresses in the largest subnet _____

Number of addresses needed for 85% growth in the largest subnet + _____
(Round up to the next whole number)

Total number of address needed for the largest subnet = _____

Start with the first subnet and arrange your sub-networks from the largest group to the smallest.

IP address range for Router A F0/0 _____

IP address range for New York _____

IP address range for Router A to Router B serial connection _____

Show your work for Problem 8 in the space below.

Practical Subnetting 9

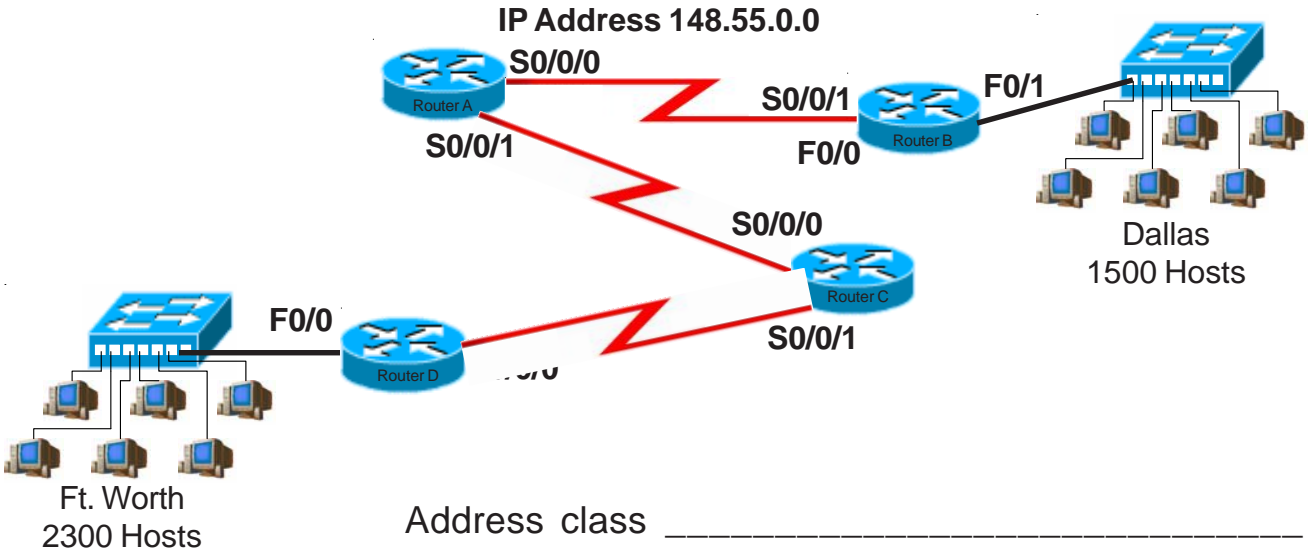

Based on the information in the graphic shown, design a network addressing scheme that will supply the **minimum number of hosts per subnet**, and allow enough extra subnets and hosts for 15% growth in all areas. Circle each subnet on the graphic and answer the questions below.

Ft. Worth
2300 Hosts

Address class _____

Custom subnet mask _____

Minimum number of subnets needed _____

Extra subnets required for 15% growth + _____
(Round up to the next whole number)

Total number of subnets needed = _____

Number of host addresses in the largest subnet group _____

Number of addresses needed for 15% growth in the largest subnet + _____
(Round up to the next whole number)

Total number of address needed for the largest subnet = _____

Start with the first subnet and arrange your sub-networks from the largest group to the smallest.

IP address range for Ft. Worth _____

IP address range for Dallas _____

IP address range for Router A to Router B serial connection _____

IP address range for Router A to Router C serial connection _____

IP address range for Router C to Router D serial connection _____

Show your work for <u>Problem 9</u> in the space below.

Practical Subnetting 10

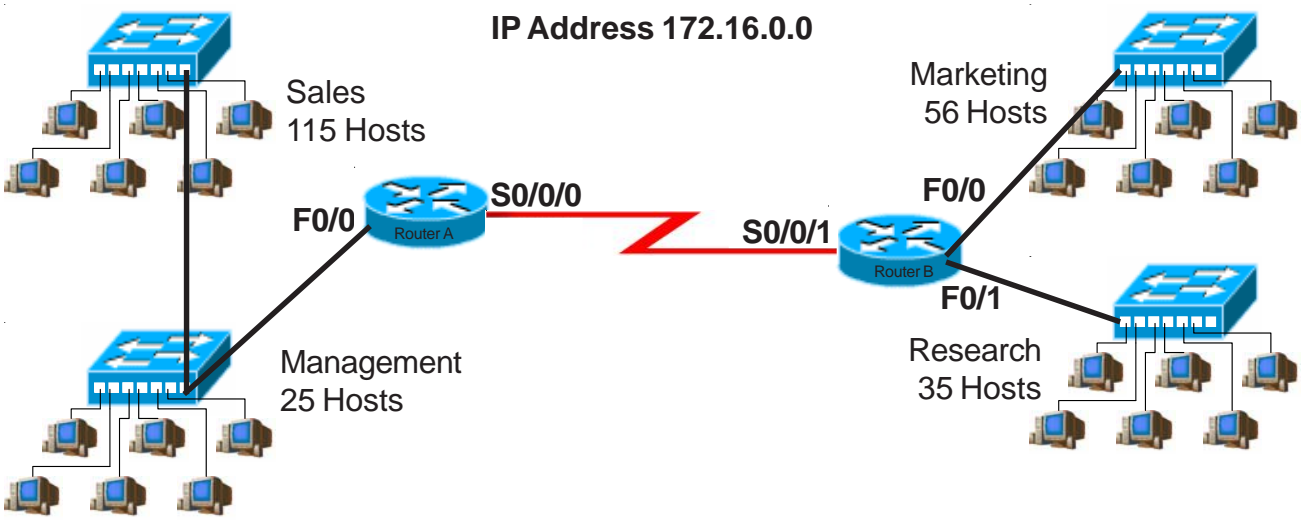

Based on the information in the graphic shown, design a network addressing scheme that will supply the **minimum number of subnets**, and allow enough extra subnets and hosts for 110% growth in all areas. Circle each subnet on the graphic and answer the questions below.

Address class _____

Custom subnet mask _____

Minimum number of subnets needed _____

Extra subnets required for 110% growth + _____
(Round up to the next whole number)

Total number of subnets needed = _____

Number of host addresses in the largest subnet group _____

Number of addresses needed for 110% growth in the largest subnet + _____
(Round up to the next whole number)

Total number of address needed for the largest subnet = _____

Start with the first subnet and arrange your sub-networks from the largest group to the smallest.

IP address range for Sales/Managemnt _____

IP address range for Marketing _____

IP address range for Research _____

IP address range for Router A to Router B serial connection _____

Show your work for Problem 10 in the space below.

Valid and Non-Valid IP Addresses

Using the material in this workbook identify which of the addresses below are correct and usable. If they are not usable addresses explain why.

IP Address: 0.230.190.192 — The network ID cannot be 0.
Subnet Mask: 255.0.0.0
Reference Page Inside Front Cover

IP Address: 192.10.10.1 — OK
Subnet Mask: 255.255.255.0
Reference Pages 28-29

IP Address: 245.150.190.10 _____
Subnet Mask: 255.255.255.0 _____
Reference Page Inside Front Cover

IP Address: 135.70.191.255 _____
Subnet Mask: 255.255.254.0 _____
Reference Pages 48-49

IP Address: 127.100.100.10 _____
Subnet Mask: 255.0.0.0 _____
Reference Pages Inside Front Cover

IP Address: 93.0.128.1 _____
Subnet Mask: 255.255.224.0 _____
Reference Pages 56-57

IP Address: 200.10.10.128 _____
Subnet Mask: 255.255.255.224 _____
Reference Pages 54-55

IP Address: 165.100.255.189 _____
Subnet Mask: 255.255.255.192 _____
Reference Pages 30-31

IP Address: 190.35.0.10 _____
Subnet Mask: 255.255.255.192 _____
Reference Pages 34-35

IP Address: 218.35.50.195 _____
Subnet Mask: 255.255.0.0 _____
Reference Page Inside Front Cover

IP Address: 200.10.10.175 /22 _____
Reference Pages 54-55 and/or Inside Front Cover _____

IP Address: 135.70.255.255 _____
Subnet Mask: 255.255.224.0 _____
Reference Pages 48-49

IP Address Breakdown

/24 8+8+8 255.255.255.0 256 Hosts	/25 8+8+8+1 255.255.255.128 128 Hosts	/26 8+8+8+2 255.255.255.192 64 Hosts	/27 8+8+8+3 255.255.255.224 32 Hosts	/28 8+8+8+4 255.255.255.240 16 Hosts	/29 8+8+8+5 255.255.255.248 8 Hosts	/30 8+8+8+6 255.255.255.252 4 Hosts
0-255	0-127	0-63		0-15	0-7	0-3
						4-7
					8-15	8-11
						12-15
				16-31	16-23	16-19
						20-23
					24-31	24-27
						28-31
				32-47	32-39	32-35
						36-39
					40-47	40-43
						44-47
				48-63	48-55	48-51
						52-55
					56-63	56-59
						60-63
		64-127		64-79	64-71	64-67
						68-71
					72-79	72-75
						76-79
				80-95	80-87	80-83
						84-87
					88-95	88-91
						92-95
				96-111	96-103	96-99
						100-103
					104-111	104-107
						108-111
				112-127	112-119	112-115
						116-119
					120-127	120-123
						124-127
	128-255	128-191		128-143	128-135	128-131
						132-135
					136-143	136-139
						140-143
				144-159	144-151	144-147
						148-151
					152-159	152-155
						156-159
				160-175	16-167	160-163
						164-167
					168-175	168-171
						172-175
				176-191	176-183	176-179
						180-183
					184-191	184-187
						188-191
		192-255		192-207	192-199	192-195
						196-199
					200-207	200-203
						204-207
				208-223	208-215	208-211
						212-215
					216-223	216-219
						220-223
				224-239	224-231	224-227
						228-231
					232-239	232-235
						236-239
				240-255	240-247	240-243
						244-247
					248-255	248-251
						252-255

Visualizing Subnets Using The Box Method

The box method is the simplest way to visualize the breakdown of subnets and addresses into smaller sizes.

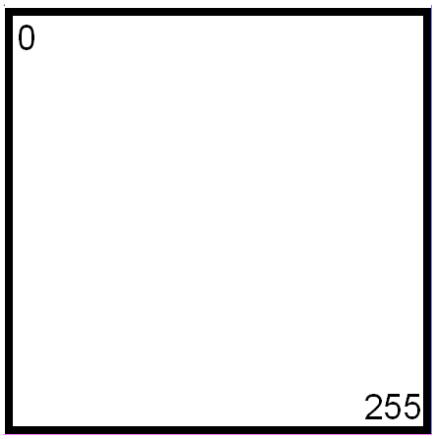

Start with a square. The whole square is a single subnet comprised of 256 addresses.

/24
255.255.255.0
256 Hosts
1 Subnet

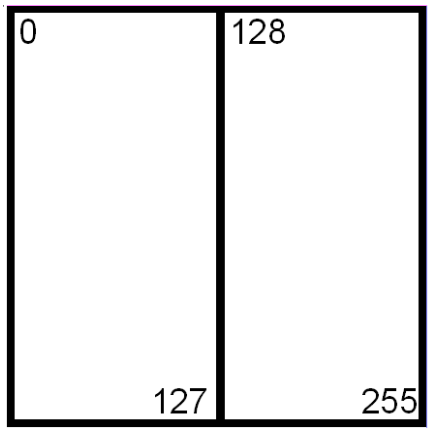

Split the box in half and you get two subnets with 128 addresses,

/25
255.255.255.128
128 Hosts
2 Subnets

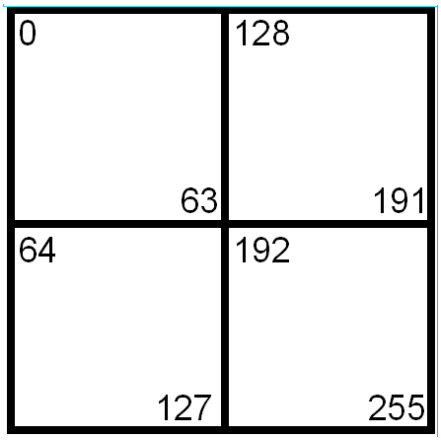

Divide the box into quarters and you get four subnets with 64 addresses,

/26
255.255.255.192
64 Hosts
4 Subnets

Split each individual square and you get eight subnets with 32 addresses,

/27
255.255.255.224
32 Hosts
8 Subnets

0 31	32 63	128 159	160 191
64 95	96 127	192 223	224 255

Split the boxes in half again and you get sixteen subnets with sixteen addresses,

/28
255.255.255.240
16 Hosts
16 Subnets

0 15	32 47	128 143	160 175
16 31	48 63	144 159	176 191
64 79	96 111	192 207	224 239
80 95	112 127	208 223	240 255

The next split gives you thirty two subnets with eight addresses,

/29
255.255.255.248
8 Hosts
32 Subnets

0 7	8 15	32 39	40 47	128 135	136 143	160 167	168 175
16 23	24 31	48 55	56 63	144 151	152 159	176 183	184 191
64 71	72 79	96 103	104 111	192 199	200 207	224 321	232 239
80 87	88 95	112 119	120 127	208 215	216 223	240 247	248 255

The last split gives sixty four subnets with four addresses each,

/30
255.255.255.252
4 Hosts
64 Subnets

0 3	8 11	32 35	40 43	128 131	136 139	160 163	168 171
4 7	12 15	36 39	44 47	132 135	140 143	164 167	172 175
16 19	24 27	48 51	56 59	144 147	152 155	176 179	184 187
20 23	28 31	52 55	60 63	148 151	156 159	180 183	188 191
64 67	72 75	96 99	104 107	192 195	200 203	224 227	232 235
68 71	76 79	100 103	108 111	196 199	204 207	228 321	236 239
80 83	88 91	112 115	120 123	208 211	216 219	240 243	248 251
84 87	92 95	116 119	124 127	212 215	220 223	244 247	252 255

Class A Addressing Guide

CIDR	# of Bits Borrowed	Subnet Mask	Total # of Subnets	Total # of Hosts	Usable # of Hosts
/8	0	255.0.0.0	1	16,777,216	16,777,214
/9	1	255.128.0.0	2	8,388,608	8,388,606
/10	2	255.192.0.0	4	4,194,304	4,194,302
/11	3	255.224.0.0	8	2,097,152	2,097,150
/12	4	255.240.0.0	16	1,048,576	1,048,574
/13	5	255.248.0.0	32	524,288	524,286
/14	6	255.252.0.0	64	262,144	262,142
/15	7	255.254.0.0	128	131,072	131,070
/16	8	255.255.0.0	256	65,536	65,534
/17	9	255.255.128.0	512	32,768	32,766
/18	10	255.255.192.0	1,024	16,384	16,382
/19	11	255.255.224.0	2,048	8,192	8,190
/20	12	255.255.240.0	4,096	4,096	4,094
/21	13	255.255.248.0	8,192	2,048	2,046
/22	14	255.255.252.0	16,384	1,024	1,022
/23	15	255.255.254.0	32,768	512	510
/24	16	255.255.255.0	65,536	256	254
/25	17	255.255.255.128	131,072	128	126
/26	18	255.255.255.192	262,144	64	62
/27	19	255.255.255.224	524,288	32	30
/28	20	255.255.255.240	1,048,576	16	14
/29	21	255.255.255.248	2,097,152	8	6
/30	22	255.255.255.252	4,194,304	4	2

Class B Addressing Guide

CIDR	# of Bits Borrowed	Subnet Mask	Total # of Subnets	Total # of Hosts	Usable # of Hosts
/16	0	255.255.0.0	1	65,536	65,534
/17	1	255.255.128.0	2	32,768	32,766
/18	2	255.255.192.0	4	16,384	16,382
/19	3	255.255.224.0	8	8,192	8,190
/20	4	255.255.240.0	16	4,096	4,094
/21	5	255.255.248.0	32	2,048	2,046
/22	6	255.255.252.0	64	1,024	1,022
/23	7	255.255.254.0	128	512	510
/24	8	255.255.255.0	256	256	254
/25	9	255.255.255.128	512	128	126
/26	10	255.255.255.192	1,024	64	62
/27	11	255.255.255.224	2,048	32	30
/28	12	255.255.255.240	4,096	16	14
/29	13	255.255.255.248	8,192	8	6
/30	14	255.255.255.252	16,384	4	2

Class C Addressing Guide

CIDR	# of Bits Borrowed	Subnet Mask	Total # of Subnets	Total # of Hosts	Usable # of Hosts
/24	0	255.255.255.0	1	256	254
/25	1	255.255.255.128	2	128	126
/26	2	255.255.255.192	4	64	62
/27	3	255.255.255.224	8	32	30
/28	4	255.255.255.240	16	16	14
/29	5	255.255.255.248	32	8	6
/30	6	255.255.255.252	64	4	2